How many mice?

Count how many mice are hiding in each mouse hole and write the correct number in the space provided. Draw your own mice in the empty mouse holes and write the correct number above.

1	2	3	4	5

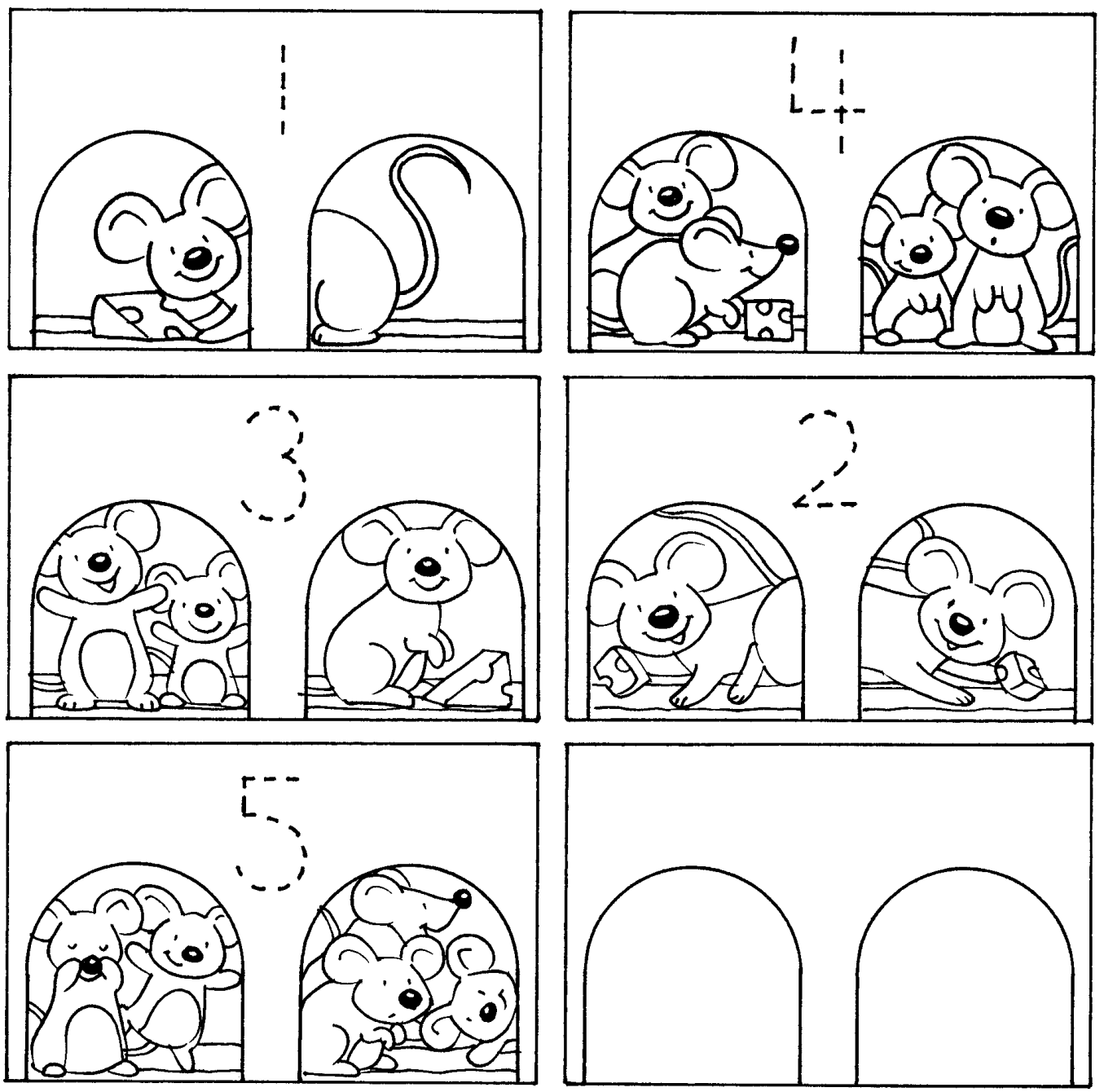

ILLUSTRATION © JON MITCHELL / BEEHIVE ILLUSTRATION